Name _____ Date _____

Trace your hand. Cover the tracing with pennies. Have an adult trace his or her hand. Cover the tracing with pennies.* Whose hand is bigger? How do you know that?

*Note: Instead of pennies, you can use pasta, beans, buttons, or another coin. You may want to do this activity twice using different materials to cover the hands. Talk about which materials took more or less to cover and why.



This work is derived from Eureka Math ™ and licensed by Great Minds. ©2015 Great Minds. eureka-math.org
GK-M3-SE-1.3.0-06.2015

Name _____ Date _____

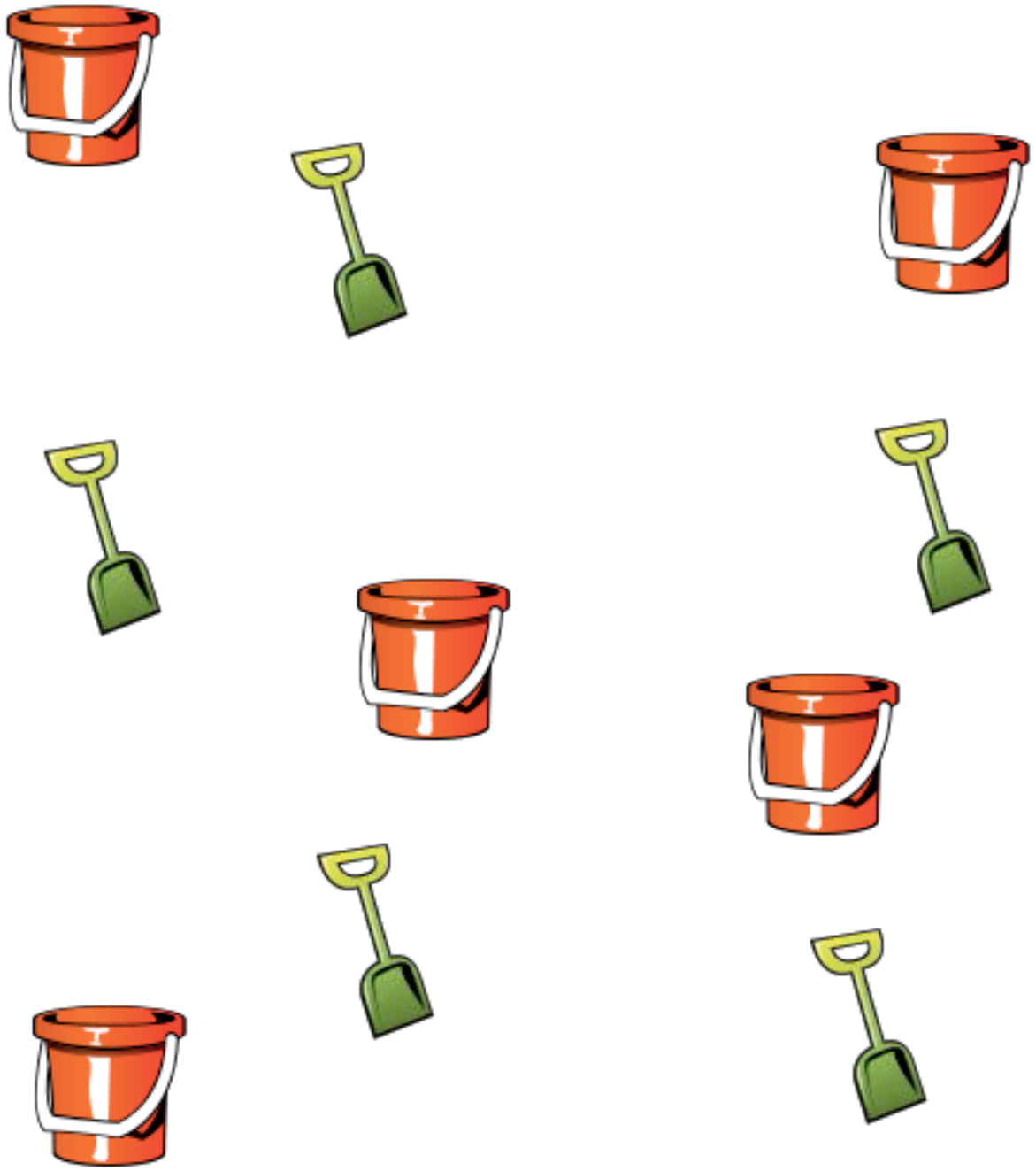

Draw straight lines with your ruler to see if there are enough shovels for the pails.

This work is derived from Eureka Math ™ and licensed by Great Minds. ©2015 Great Minds. eureka-math.org
GK-M3-SE-1.3.0-06.2015

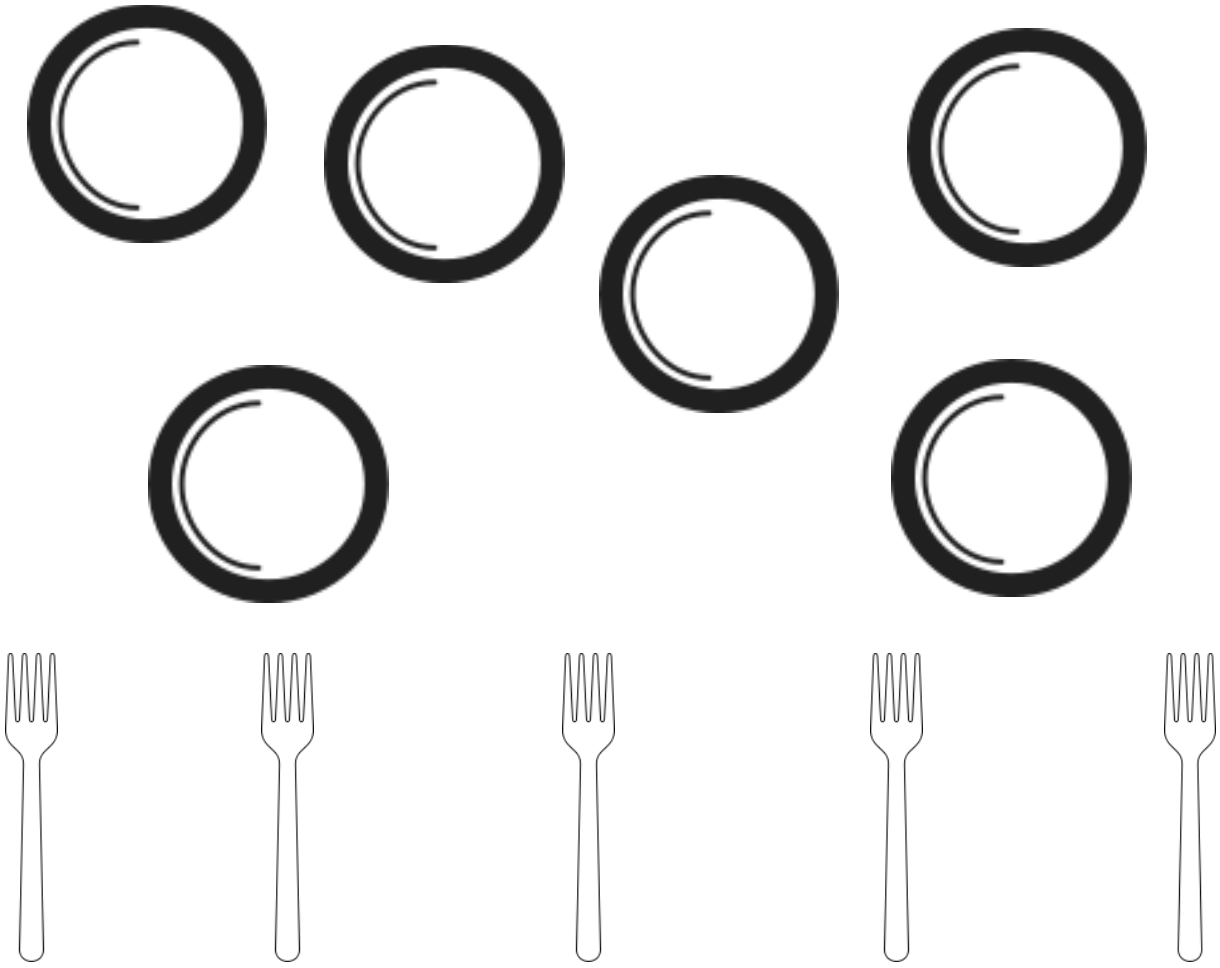

Make sure there is a fork for every plate. Draw straight lines with a ruler from each plate to a fork. If there are not enough forks, draw one.

You have 4 fishes. Draw enough fish bowls so you can put 1 fish in each fish bowl.



This work is derived from Eureka Math ™ and licensed by Great Minds. ©2015 Great Minds. eureka-math.org
GK-M3-SE-1.3.0-06.2015

Name _____ Date _____

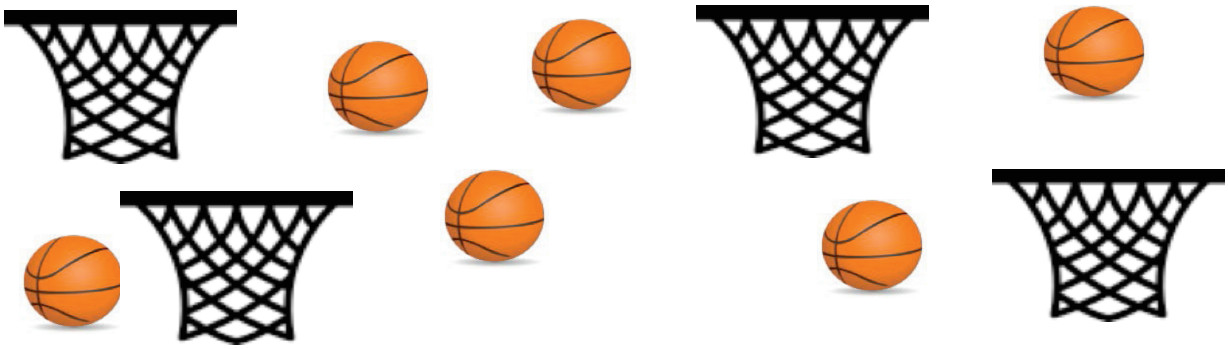

Draw straight lines with your ruler to see if there is one hoop for each ball.

Are there *more* 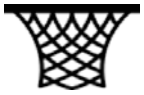 or 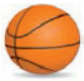 ?

Write the number of 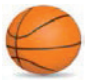 . ☐

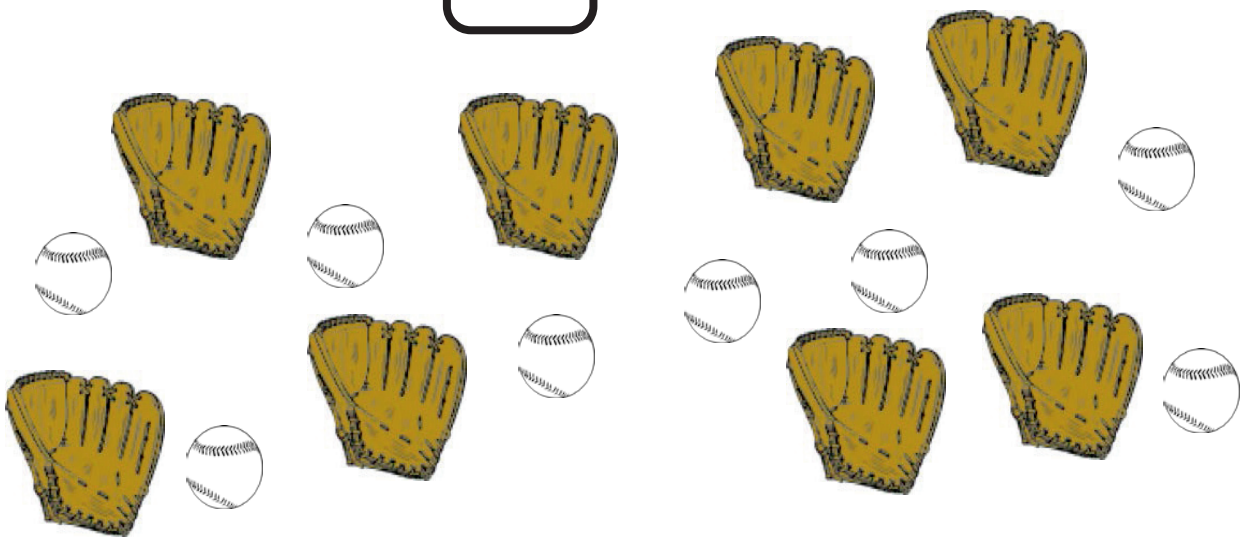

Write the number of 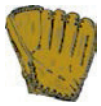 . Write the number of 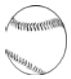 . ☐

Are there the same number of 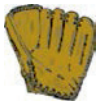 as 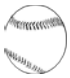 ? Circle Yes or No.



This work is derived from Eureka Math ™ and licensed by Great Minds. ©2015 Great Minds. eureka-math.org
GK-M3-SE-1.3.0-06.2015

Name _____ Date _____

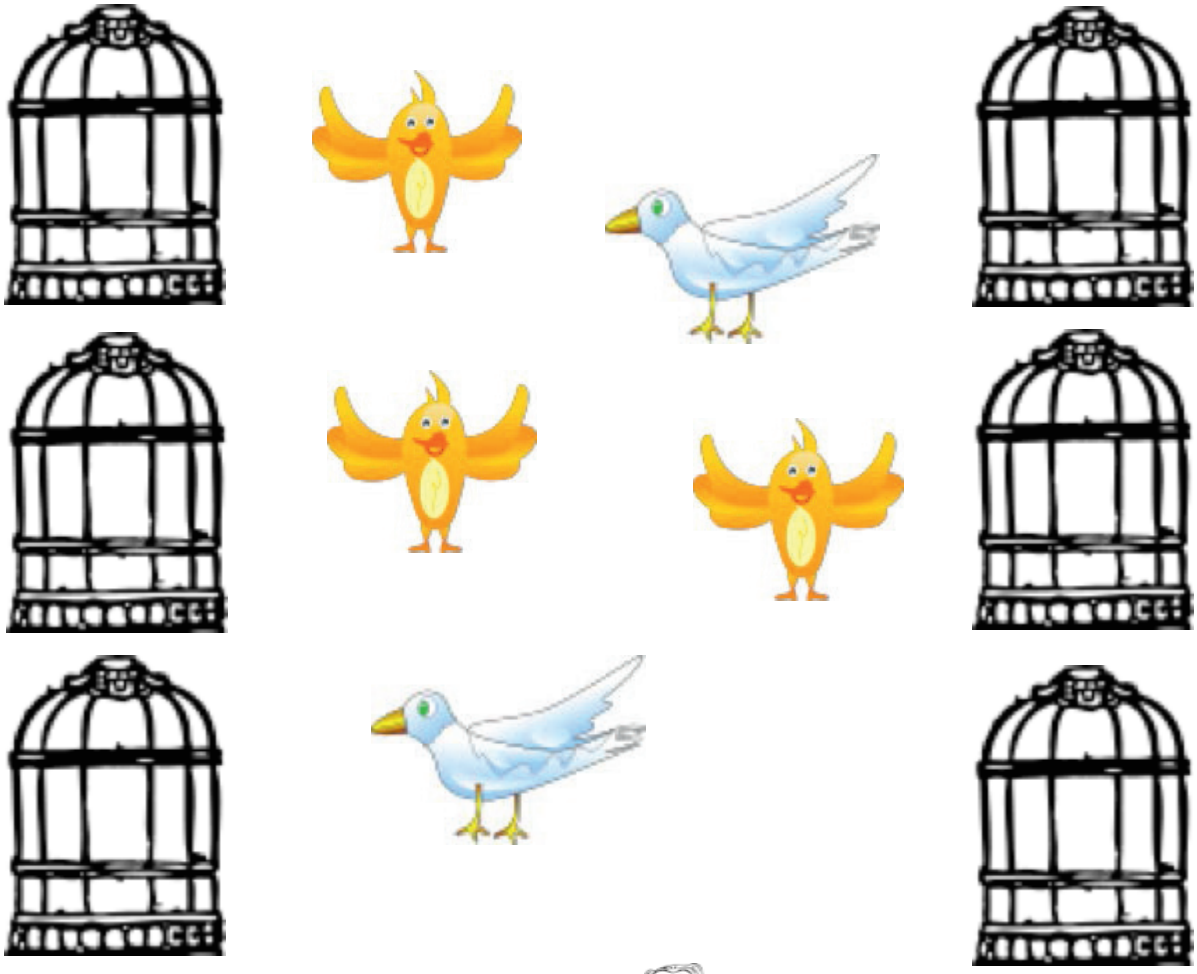

Draw another bird so there are the same number of birds as bird cages.

On the back of your paper, draw 5 dogs 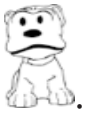 .

Draw dog houses 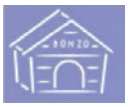 so there are *fewer* dog houses 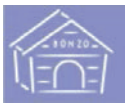 than dogs 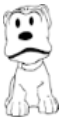 .

Draw bones 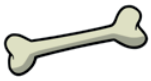 so there are the *same* number of bones as dogs 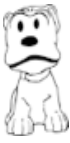 .



This work is derived from Eureka Math ™ and licensed by Great Minds. ©2015 Great Minds. eureka-math.org
GK-M3-SE-1.3.0-06.2015

Name _____ Date _____

On the first chain, color the first 3 beads blue.
On the next chain, color more than 3 beads red.

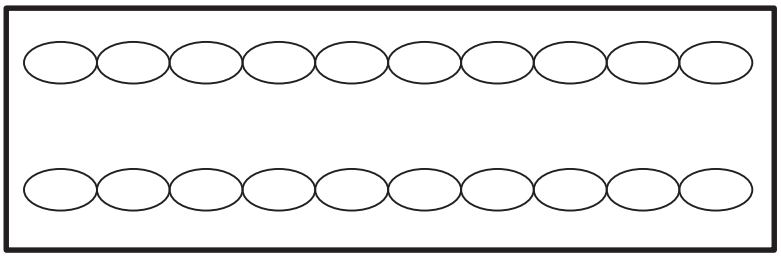

How many beads did you color red? Write the number in the box.

_____ red beads is more than 3.

---

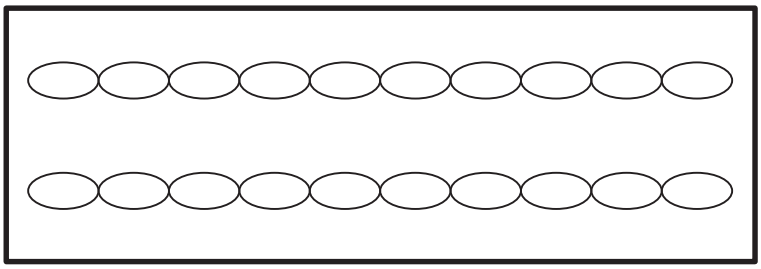

On the first chain, color the first 5 beads green.
On the next chain, color fewer than 5 beads yellow.
How many beads did you color yellow? Write the number in the box.

_____ yellow beads is fewer than 5.

---

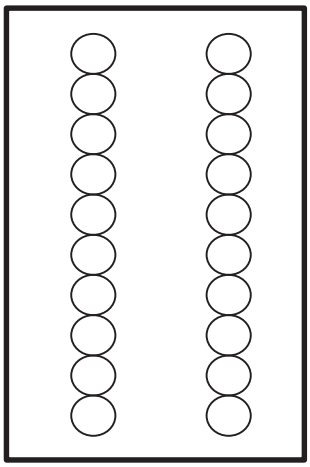

Color 2 beads brown in the first column.

Color more than 2 beads blue in the second column.

How many beads did you color in the second column? Write the number in the box.

_____ blue beads is more than 2.



This work is derived from Eureka Math ™ and licensed by Great Minds. ©2015 Great Minds. eureka-math.org
GK-M3-SE-1.3.0-06.2015

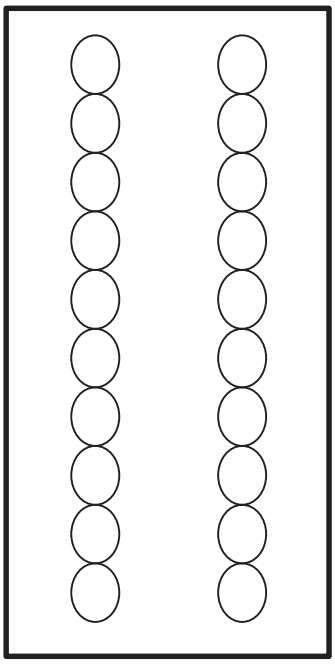

Color 9 beads red in the first column.

Color fewer than 9 beads green in the second column.

How many beads did you color in the second column? Write the number in the box.

_____ green beads is fewer than 9.

Draw a chain with more than 3 beads but fewer than 10 beads.

Draw a chain that has fewer than 10 beads but more than 4 beads.



This work is derived from Eureka Math ™ and licensed by Great Minds. ©2015 Great Minds. eureka-math.org
GK-M3-SE-1.3.0-06.2015

Name _____ Date _____

Which has more? The 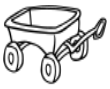 or 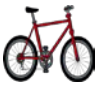 ?

Circle the set that has more.

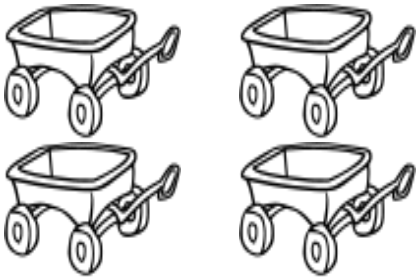

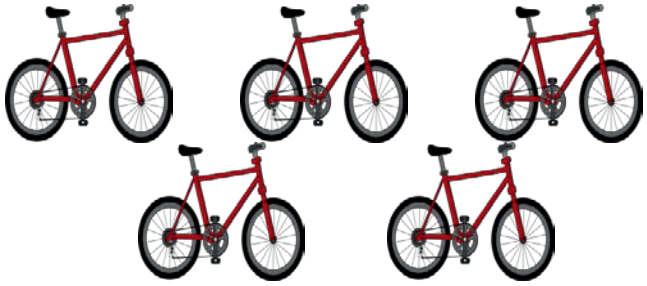

Which has fewer? The 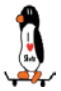 or 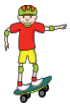 ?

Circle the set that has fewer.

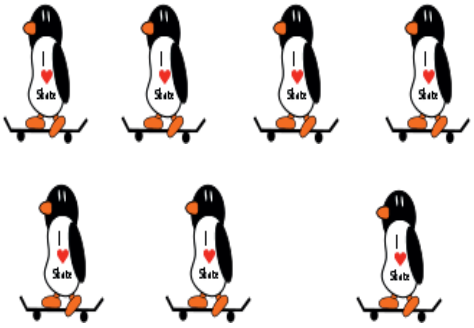

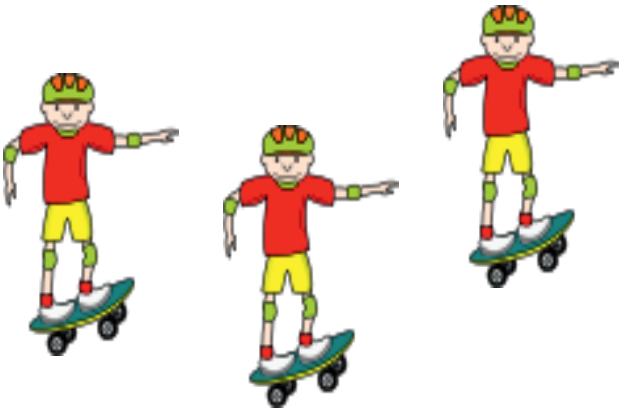

Which has fewer? The 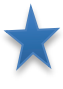 or 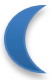 ?

Circle the set that has fewer.

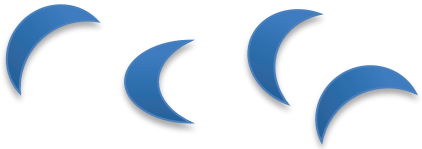

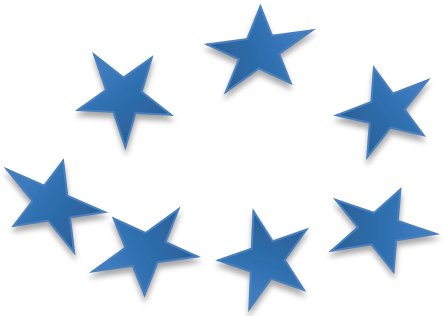

On the back of your paper, draw a set of 5 books. Draw some apples. Are there fewer apples or fewer books?



This work is derived from Eureka Math ™ and licensed by Great Minds. ©2015 Great Minds. eureka-math.org
GK-M3-SE-1.3.0-06.2015

Name _____ Date _____

Count the birds. In the next box, draw the same number of nests as birds.

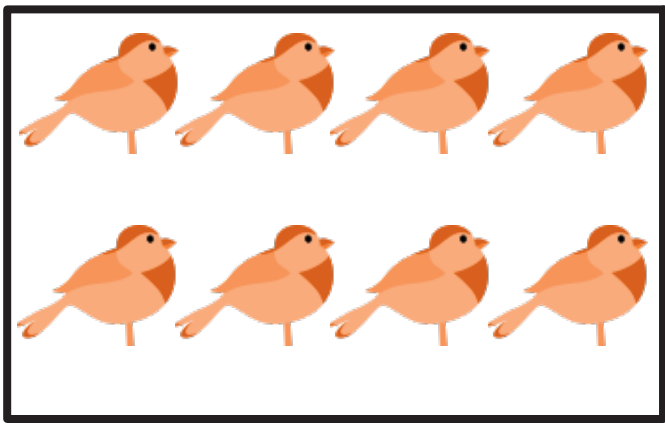

Count the houses. In the next box, draw the same number of trees as houses.

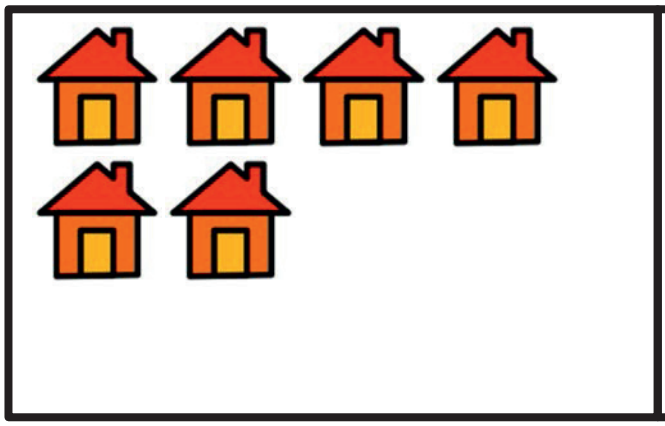

Count the monkeys. In the next box, draw the same number of bananas as monkeys.

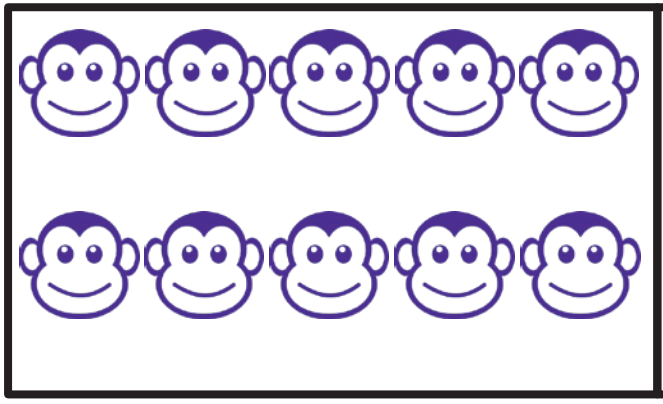

On the back of your paper, draw some pencils. Then, draw a crayon for each pencil.



This work is derived from Eureka Math ™ and licensed by Great Minds. ©2015 Great Minds. eureka-math.org
GK-M3-SE-1.3.0-06.2015