Name _____ Date _____

Draw 5 triangles in a row. Draw another 5 triangles in a row under them.

How many triangles did you draw? Write the number.

Write how many.

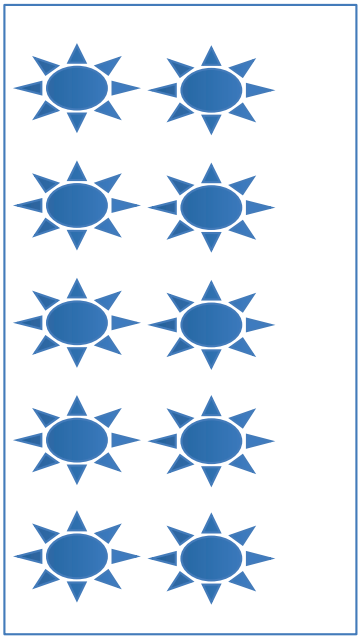

Write how many.

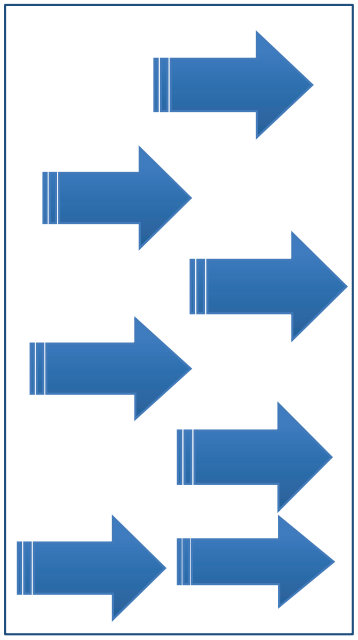

©2016 Great Minds. eureka-math.org

Name _____ Date _____

Draw more 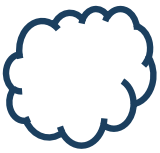 to make 10.

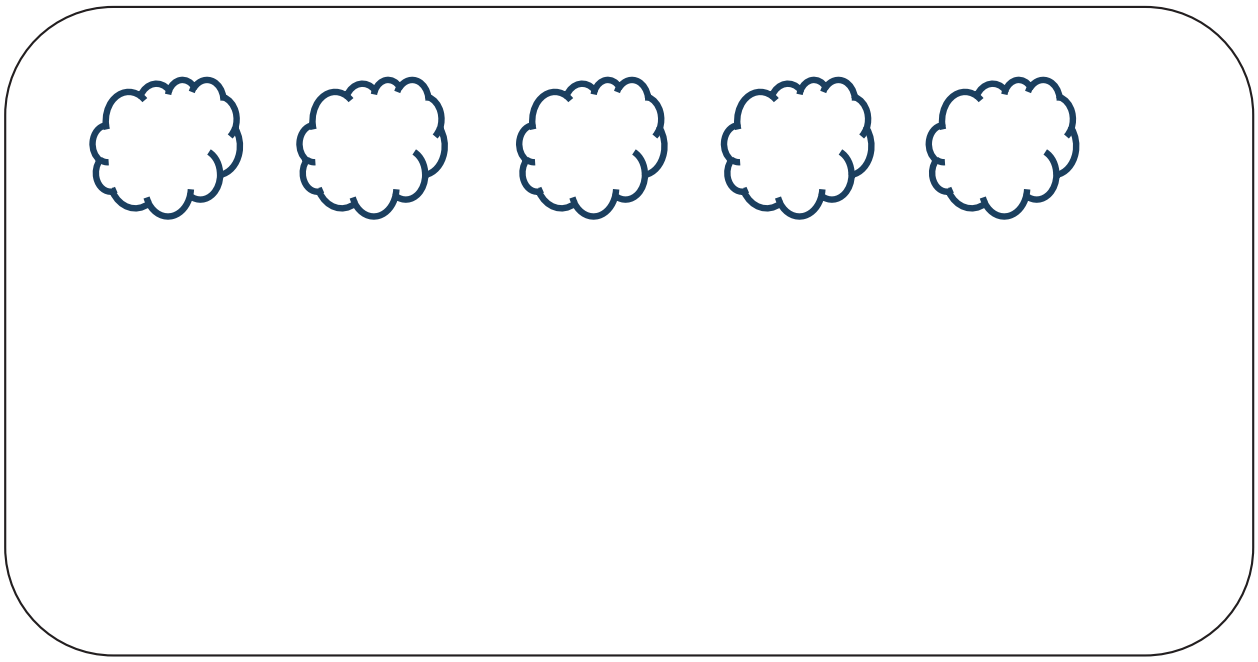

Draw more 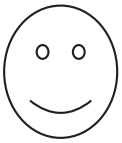 to make 10.

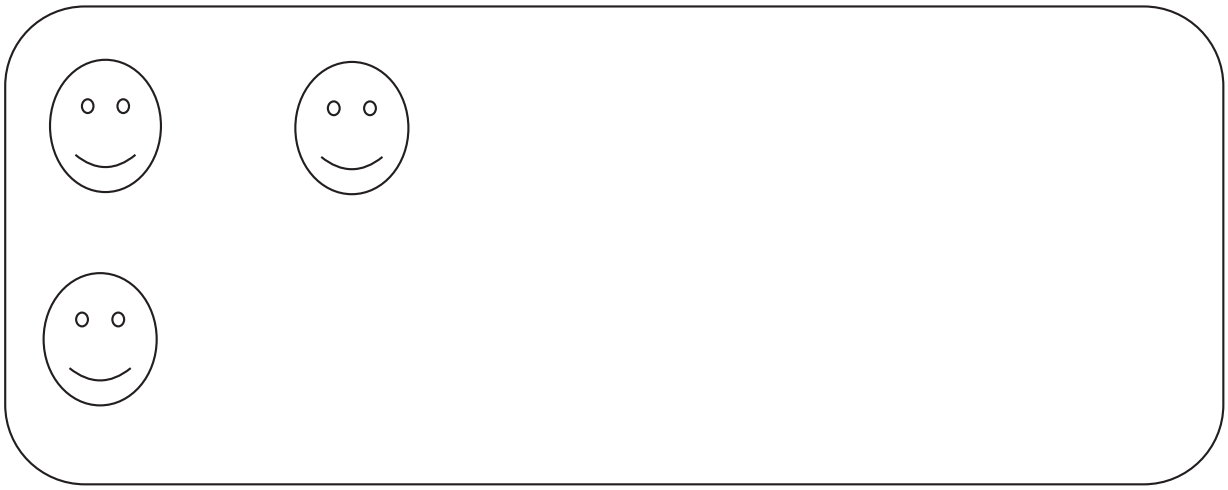

©2016 Great Minds. eureka-math.org

Name _____ Date _____

Make up a story about 10 things in your house. Draw a picture to go with your story. Be ready to share your story at school.

©2016 Great Minds. eureka-math.org

Name _____ Date _____

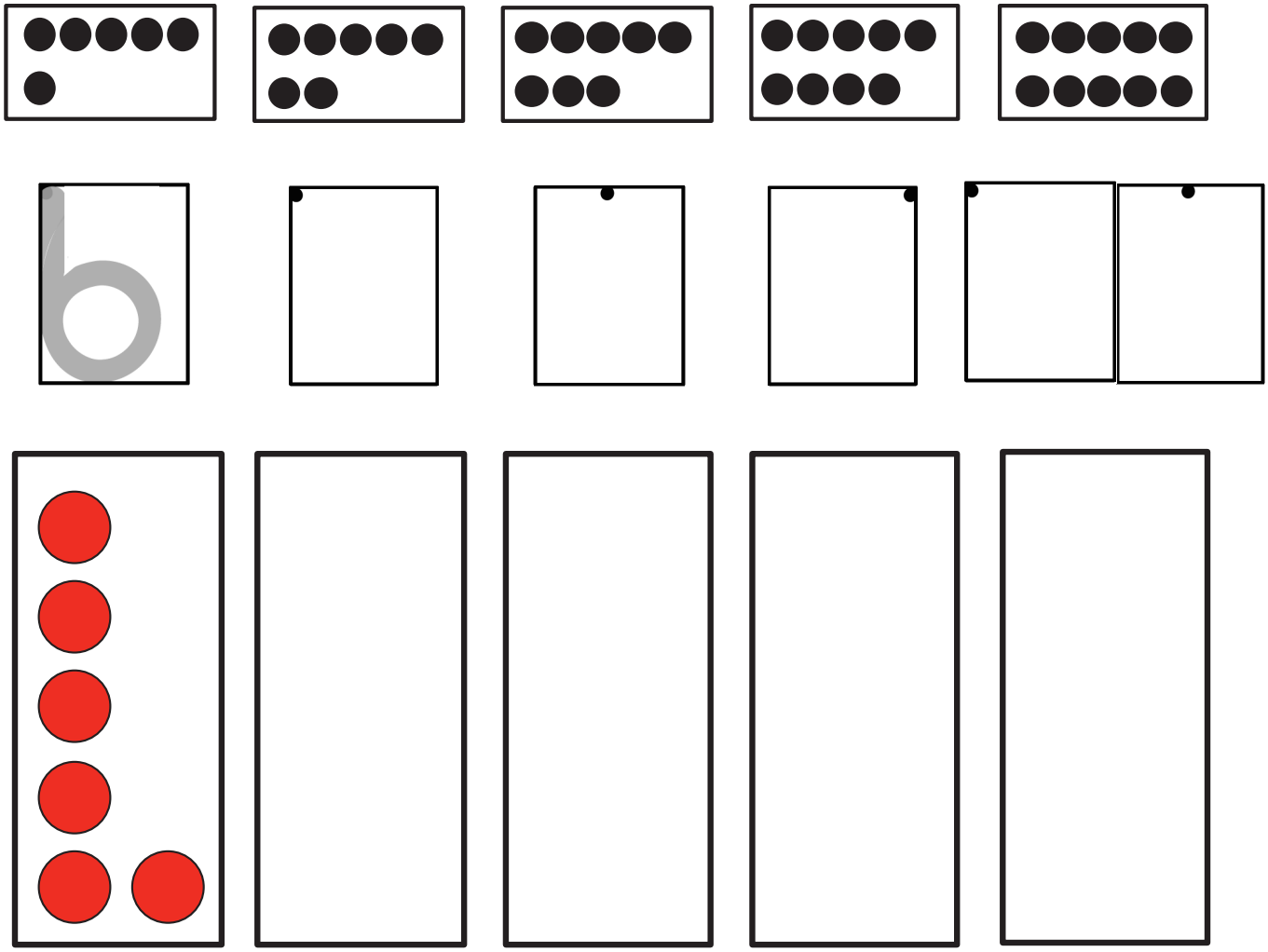

Count the dots. Write how many. Draw the same number of dots below, but going up and down instead of across. The number 6 has been done for you.

©2016 Great Minds. eureka-math.org

Name _____ Date _____

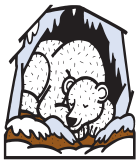

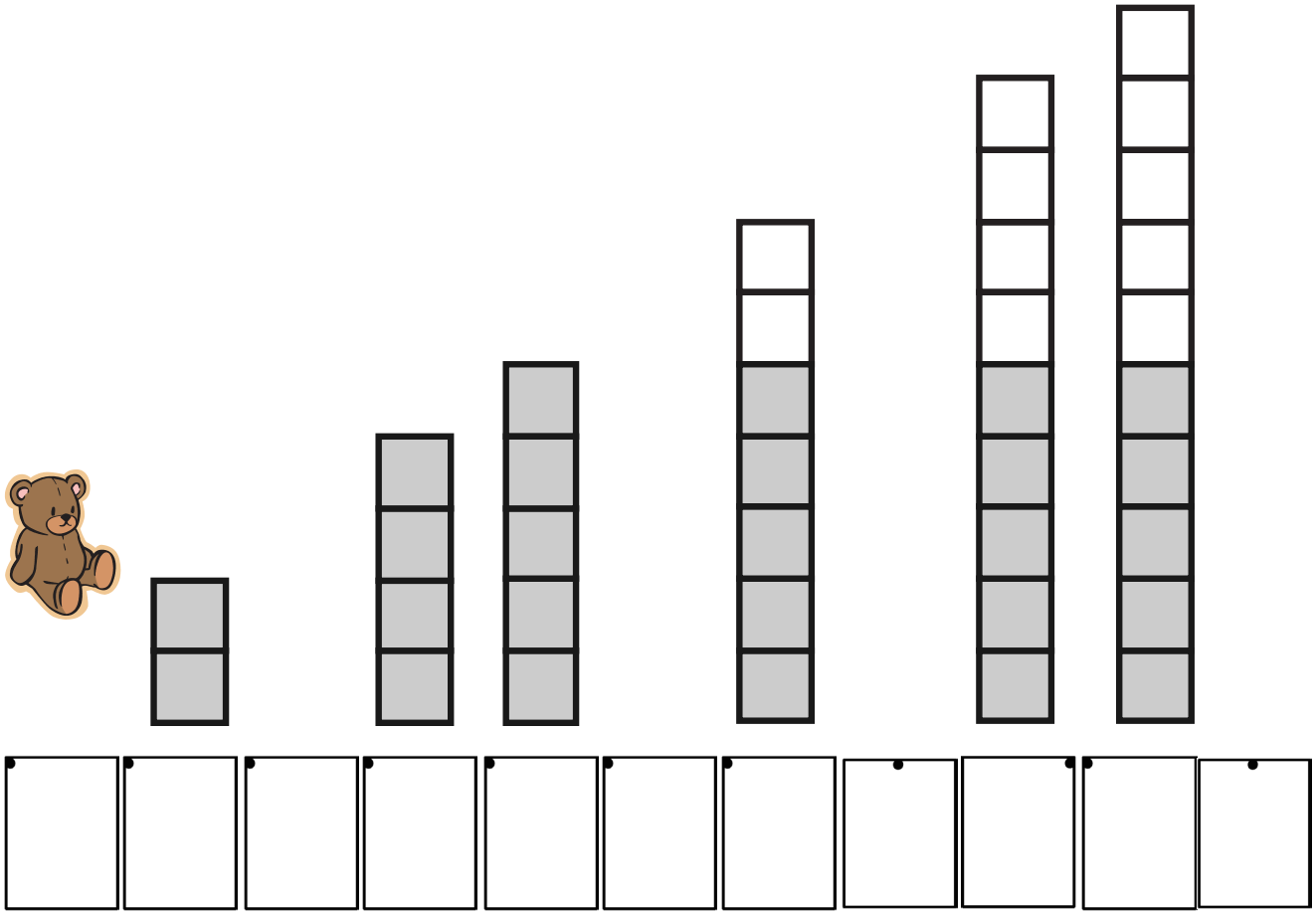

Draw the missing stairs. Write the numbers below each step.

Ask someone to help you write about what you think baby bear will do now that you have helped him to get home. Use the back of this paper.

©2016 Great Minds. eureka-math.org

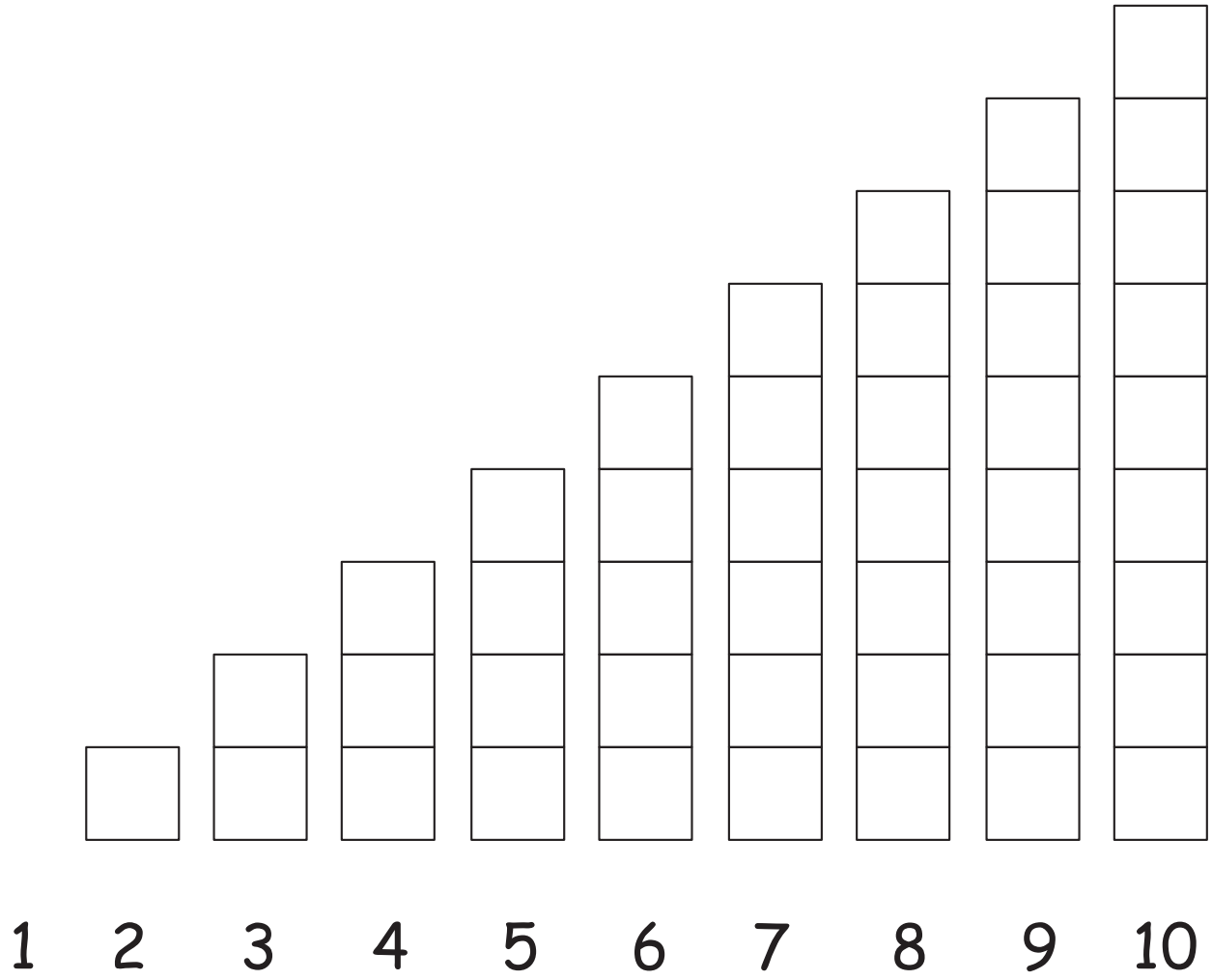

Draw 1 more cube on each stair so the cubes match the number. Say as you draw, "1. One more is two. 2. One more is three."

©2016 Great Minds. eureka-math.org

Name _____ Date _____

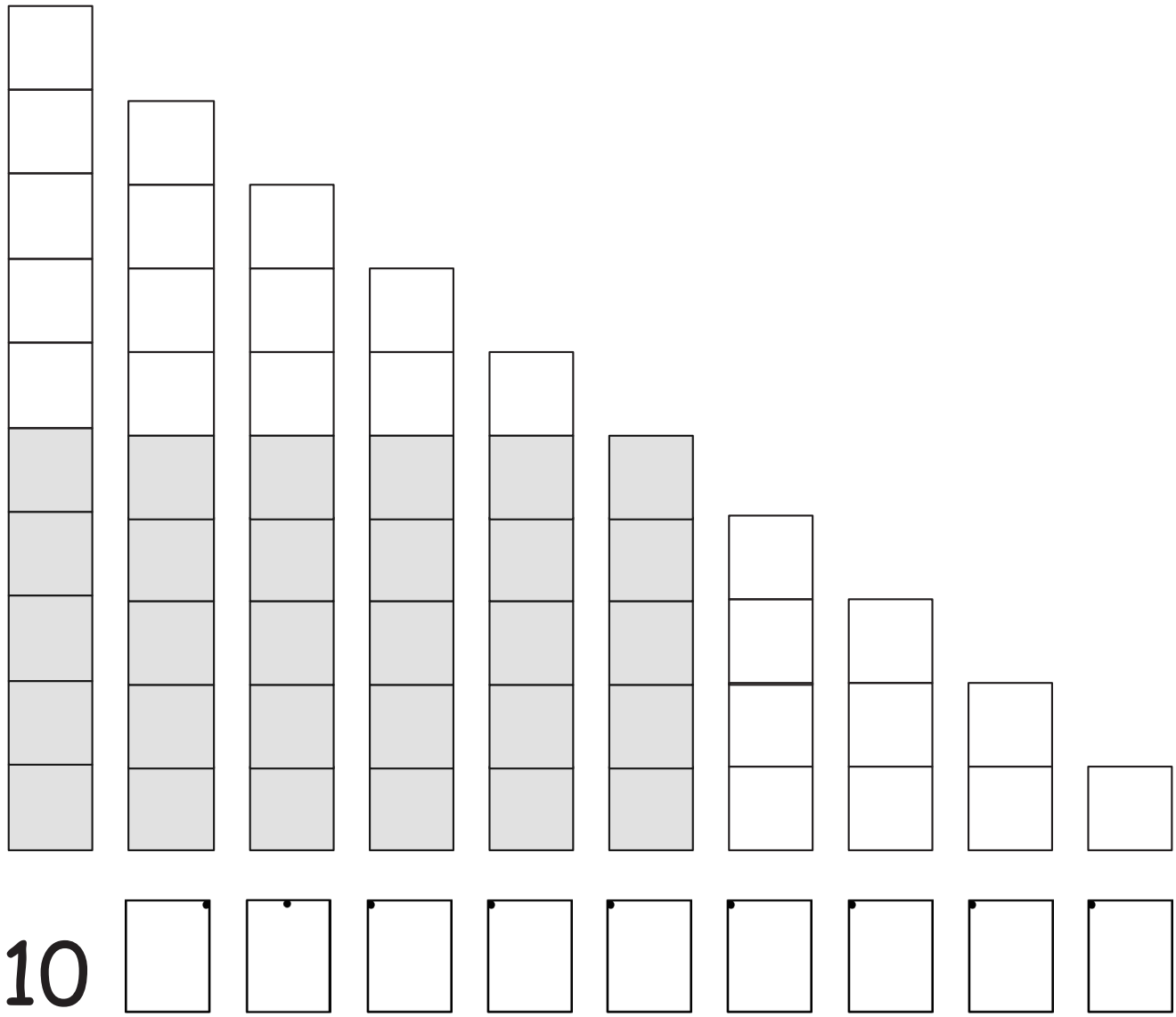

Count all the squares in each tower, and write how many. Share with someone what you notice!

©2016 Great Minds. eureka-math.org