Name _____ Date _____

Draw one more square. Color all the squares, and write how many.

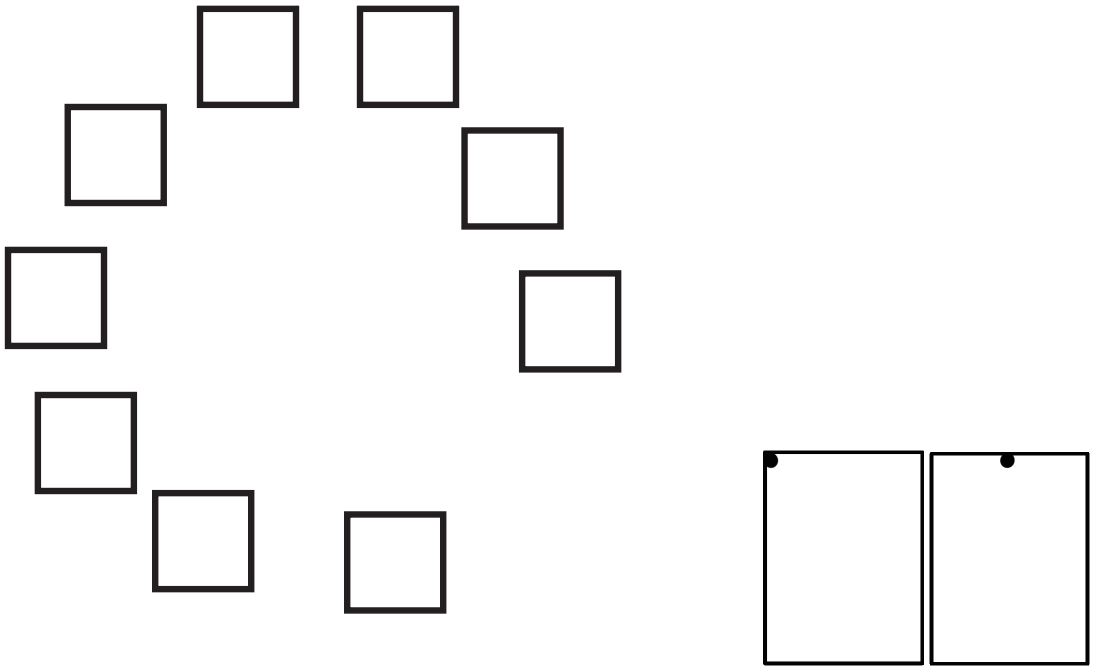

Draw one more cloud. Color all the clouds, and write how many.

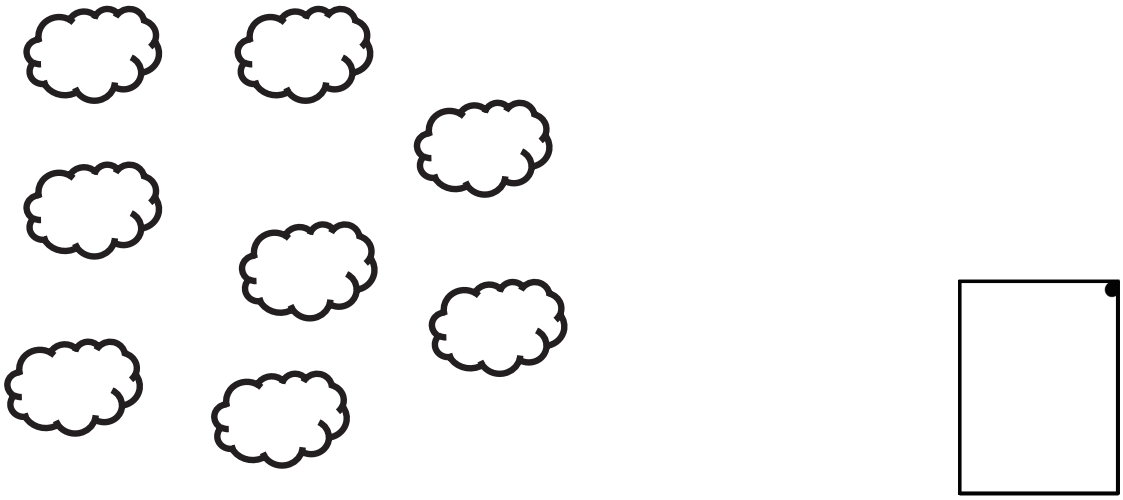

©2016 Great Minds. eureka-math.org

Name _____ Date _____

Write the missing numbers.

☐, 2, ☐, ☐, ☐, 6, 7, ☐, ☐, 10

Draw X's or O's to show 1 more.

XX	X		XXXX X
OOOO O	OOO	OOOO OOO	O O O O

Tell someone a story about "1 more…and then 1 more." Draw a picture about your story.

©2016 Great Minds. eureka-math.org

Name _____ Date _____

Draw bracelets with the number of beads shown.

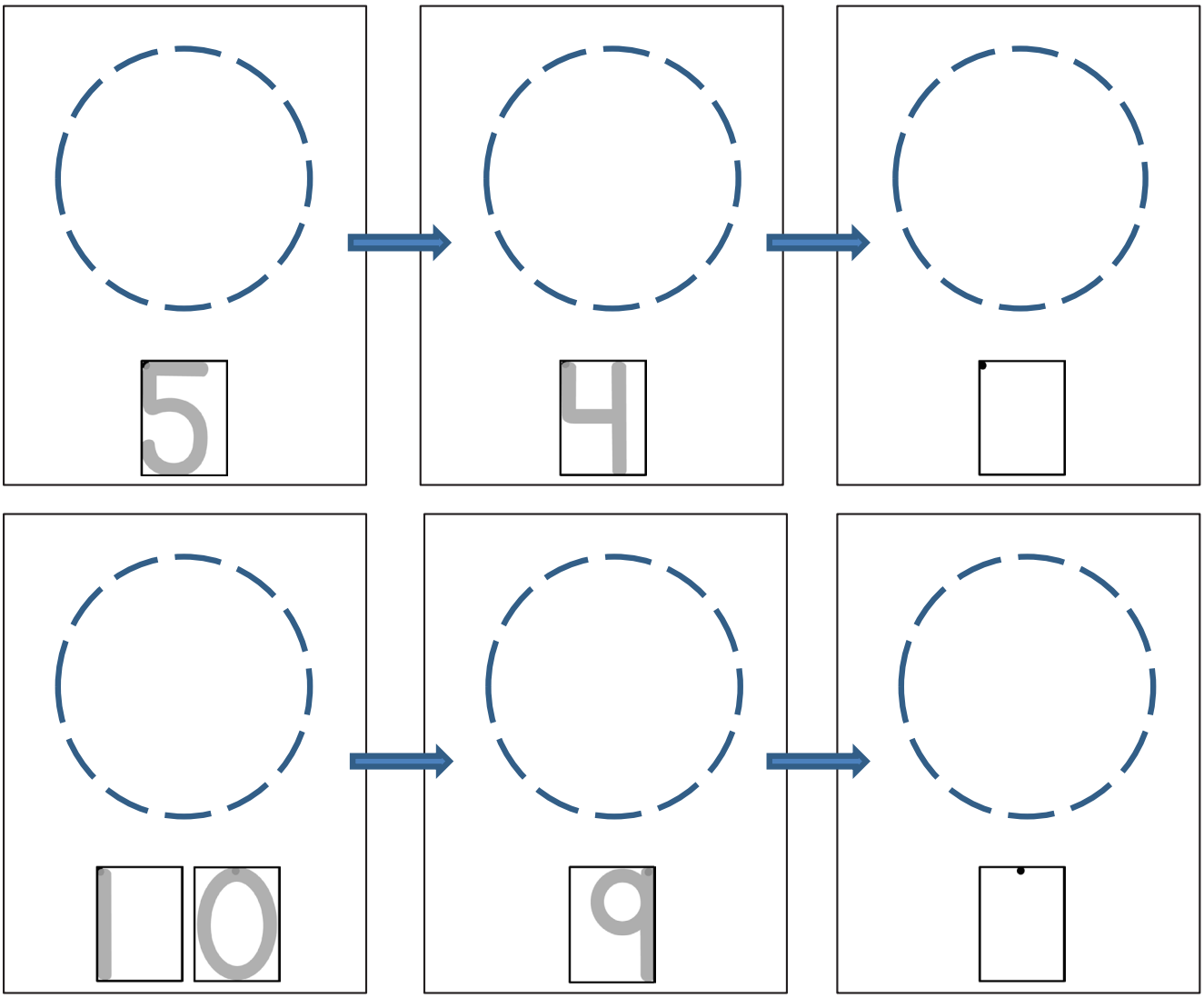

Write the missing number. Hint: The missing number is 1 less!

Fill in the missing numbers.

10, ☐, 8, 7, ☐, ☐, ☐, ☐, 3, 2, 1, ☐

©2016 Great Minds. eureka-math.org

Name _____ Date _____

Draw bracelets with the number of beads shown.

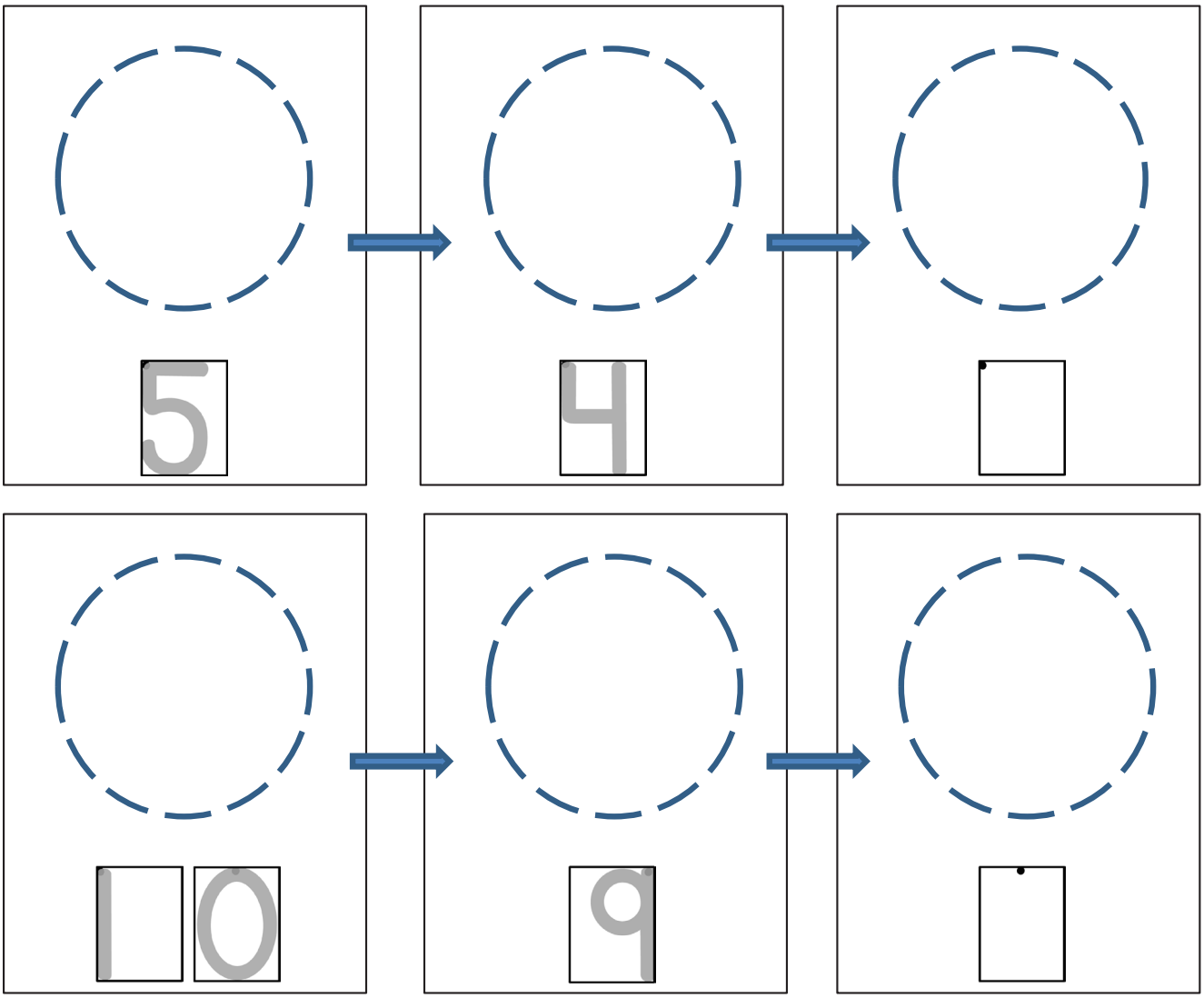

Write the missing number. Hint: The missing number is 1 less!

Fill in the missing numbers.

10, ☐, 8, 7, ☐, ☐, ☐, ☐, 3, 2, 1, ☐

©2016 Great Minds. eureka-math.org