Name _____ Date _____

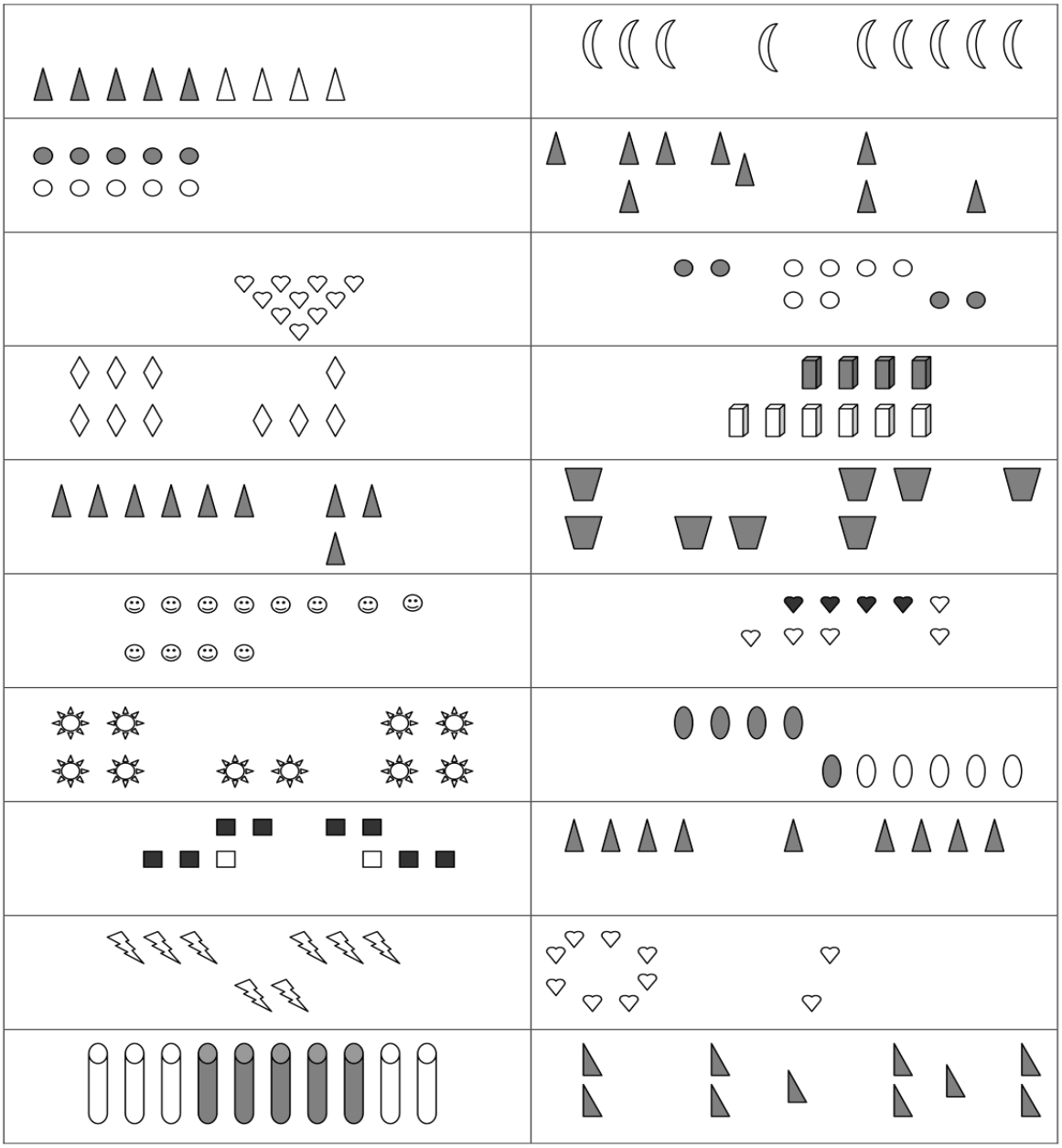

Circle 10.

Count the number of times you circled 10 ones. Tell a friend or an adult how many times you circled 10 ones.

©2015 Great Minds. eureka-math.org
GK-M5-SE-1.3.1-07.2015

Name _____ Date _____

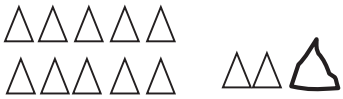

10 ones and 3 ones

Draw more to show the number.

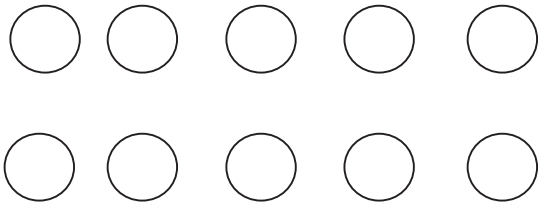

10 ones and 2 ones

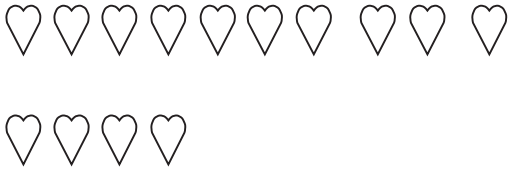

10 ones and 5 ones

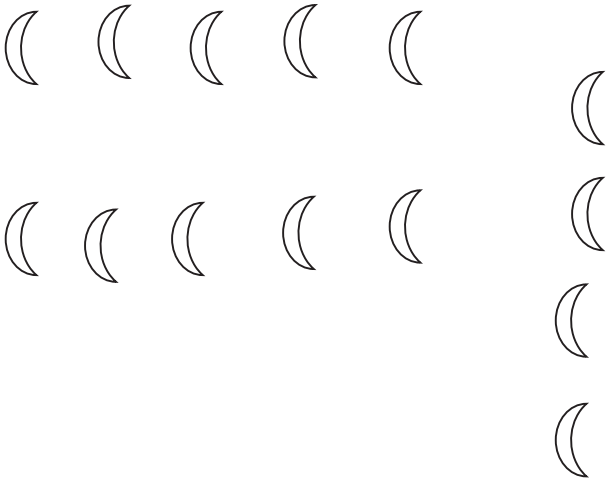

10 ones and 7 ones

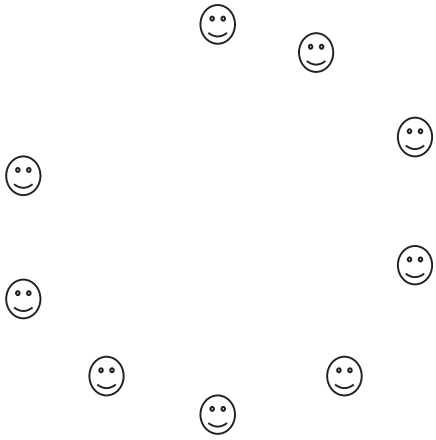

10 ones and 4 ones

©2015 Great Minds. eureka-math.org
GK-M5-SE-1.3.1-07.2015

Name _____ Date _____

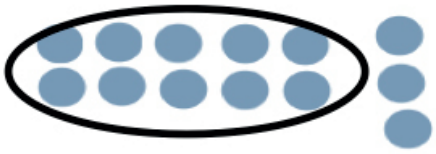

I have 10 ones and 3 ones.

Circle 10 things. Tell how many there are in two parts, 10 ones and some more ones.

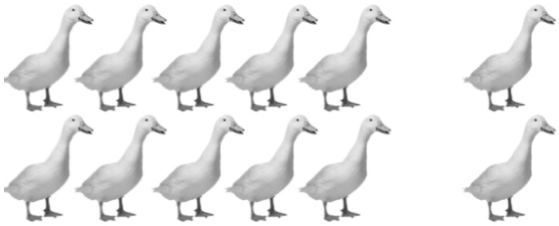

I have 10 ones and ___ ones.

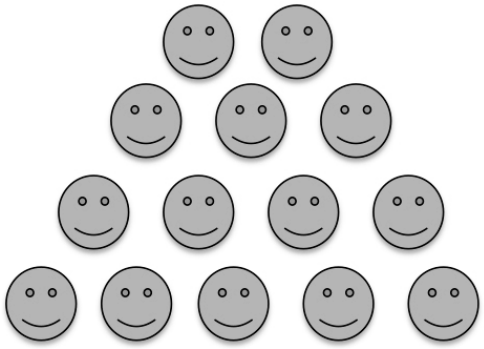

I have 10 ones and ___ ones.

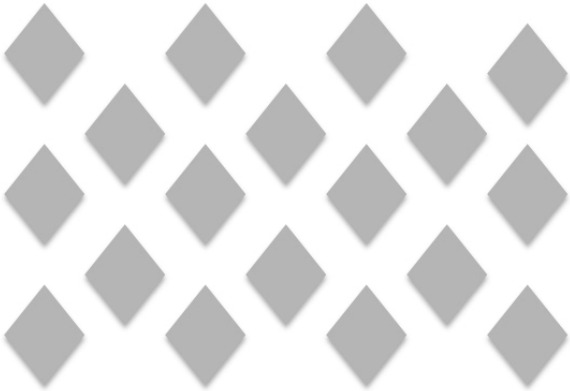

I have ___ ones and ___ ones.

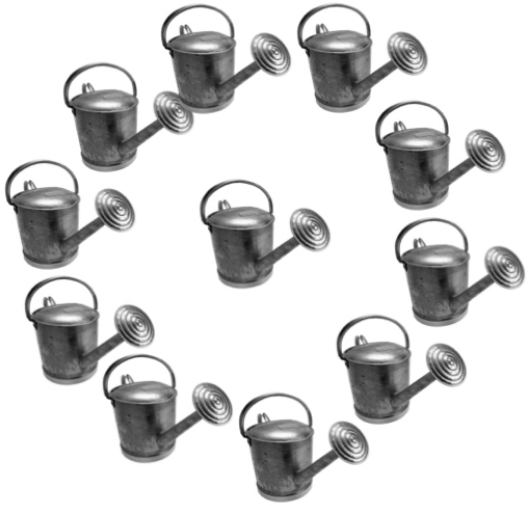

I have ___ ones and ___ ones.

©2015 Great Minds. eureka-math.org
GK-M5-SE-1.3.1-07.2015

Name _____ Date _____

OOOOO XXX
OOOOO

10 3

Draw a line to match each picture with the numbers the Say Ten way.

OOOOO X
OOOOO

10 1

OOOOO XX
OOOOO

10 6

OOOOO XXX
OOOOO

10 10

OOOOO XXXXX
OOOOO X

10 2

OOOOO XXXXX
OOOOO XXXXX

10 3

©2015 Great Minds. eureka-math.org
GK-M5-SE-1.3.1-07.2015

Name _____ Date _____

Write the numbers that go before and after, counting the Say Ten way.

BEFORE	NUMBER	AFTER
10 and 3	10 and 4	10 and 5
and	10 and 2	and
and	10 and 5	and
and	10 and 6	and
and	10 and 1	and
and	10 and 9	and

©2015 Great Minds. eureka-math.org
GK-M5-SE-1.3.1-07.2015