Name _____ Date _____

Draw stars to show the number as a number bond of 10 ones and some ones. Show each example as two addition sentences of 10 ones and some ones.

***** *****	*

11

10 + 1 = 11
11 = 10 + 1

* * * * * * * * * *	

15

	* * * * * * *

17

©2015 Great Minds. eureka-math.org
GK-M5-SE-1.3.1-07.2015

* * * * * * * * * *	

19

14

* * * * * * * * * *	

20

©2015 Great Minds. eureka-math.org
GK-M5-SE-1.3.1-07.2015

Name _____ Date _____

Complete the number bonds and number sentences. Draw the cubes of the missing part.

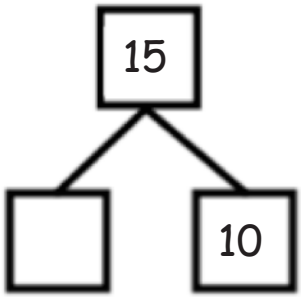

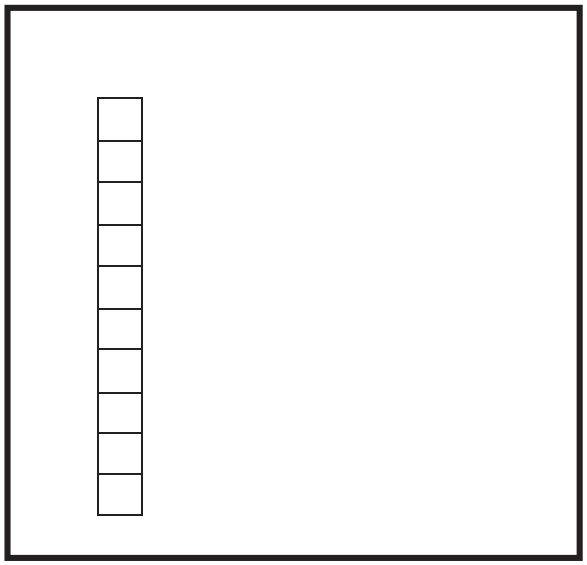

15 = _____ + 10

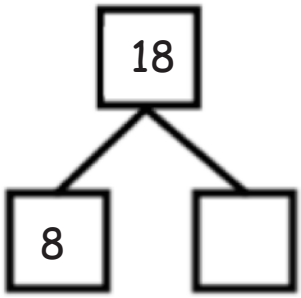

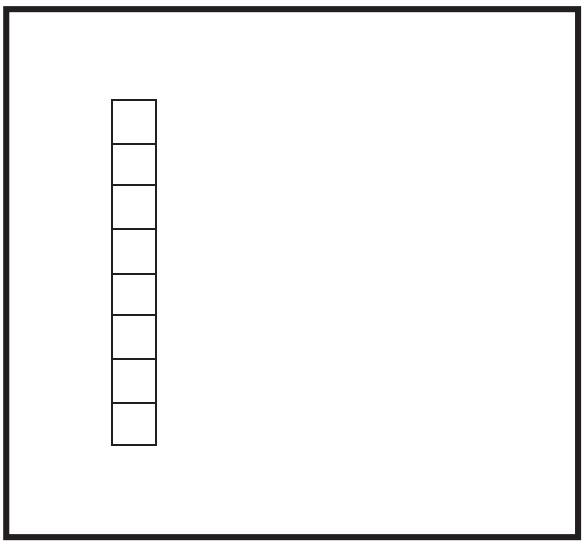

_____ + 8 = 18

©2015 Great Minds. eureka-math.org
GK-M5-SE-1.3.1-07.2015

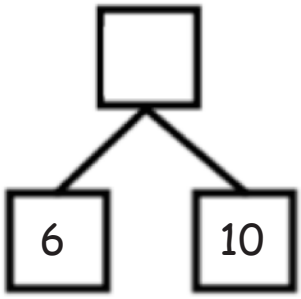

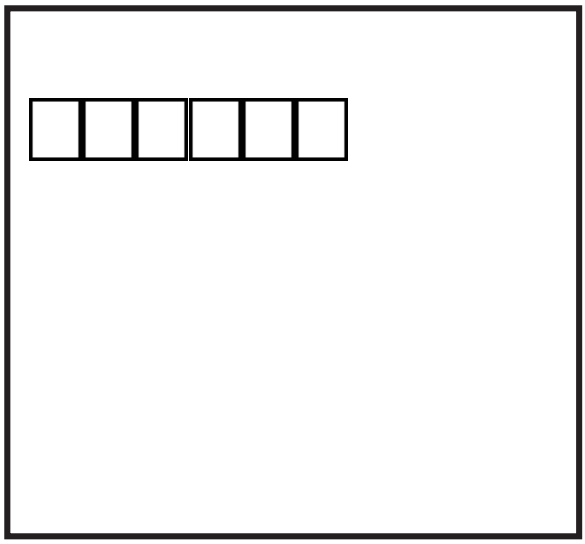

6 + _____ = 16

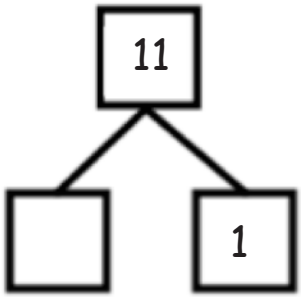

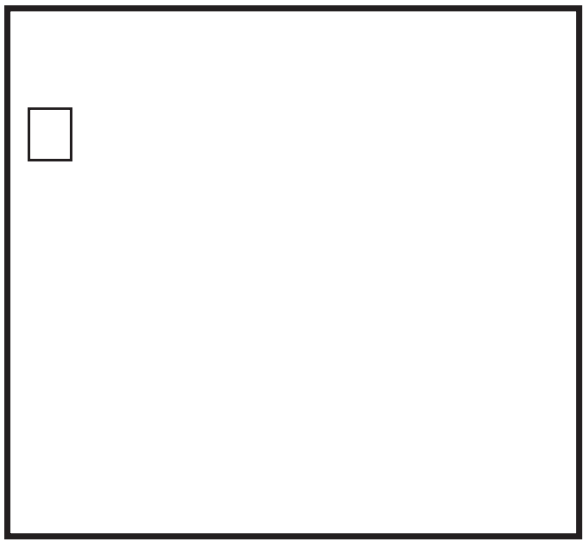

1 + _____ = 11

©2015 Great Minds. eureka-math.org
GK-M5-SE-1.3.1-07.2015

Name _____ Date _____

Fill in the number bond.
Check the group with *more*.

7: 5, 2 XXXXX XX	8: 5, 3 XXXXX XXX ✓

16: 10, ☐ XXXXX XXXXX OOOOO O	17: 10, ☐ XXXXX XXXXX OOOOO OO
13: ☐, 3 XXXXX XXXXX OOO	11: 10, ☐ XXXXX XXXXX O
☐: 10, 2 XXXXX XXXXX OO	☐: 10, 10 XXXXX XXXXX OOOOO OOOOO

©2015 Great Minds. eureka-math.org
GK-M5-SE-1.3.1-07.2015

Name _____ Date _____

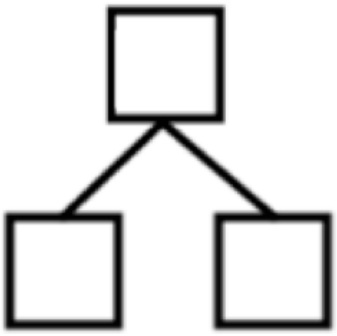

Bob bought 7 sprinkle donuts and 10 chocolate donuts. Draw and show all of Bob's donuts.

Write an addition sentence to match your drawing.

_____ _____ _____

Fill in the number bond to match your sentence.

©2015 Great Minds. eureka-math.org
GK-M5-SE-1.3.1-07.2015

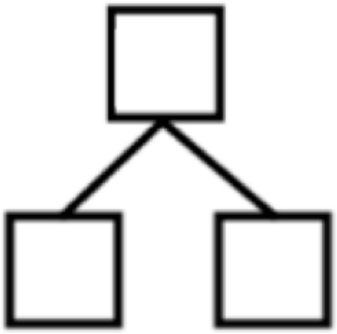

Fran has 17 baseball cards. Show Fran's baseball cards as 10 ones and some ones.

Write an addition sentence and a number bond that tell about the baseball cards.

_____ _____ _____

©2015 Great Minds. eureka-math.org
GK-M5-SE-1.3.1-07.2015

Rabbit and Froggy's Matching Race

Directions: Play Rabbit and Froggy's Matching Race with a friend, relative, or parent to help your animal reach its food first! The first animal to reach the food wins.

- Put your Teen number and Dot cards face down in rows with Teen numbers in one row and Dot cards in another row.
- Flip to find 2 cards that match.
  Place cards back in the same place if they don't match.
  Continue until you find a match.

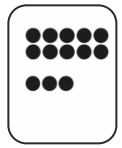

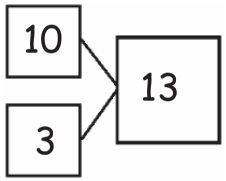

13

- Write a number bond to match.

Hop 1 space if you get it right!

- Write a number sentence .

13 = 10 + 3

Hop 1 space again if you get it right!

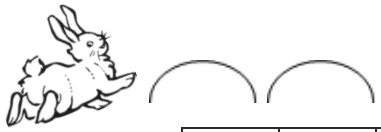

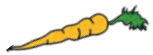

10	11	12	13	14	15	16	17	18	19	20

EUREKA MATH™
©2015 Great Minds. eureka-math.org
GK-M5-SE-1.3.1-07.2015