Name _____ Date _____

Color 4.

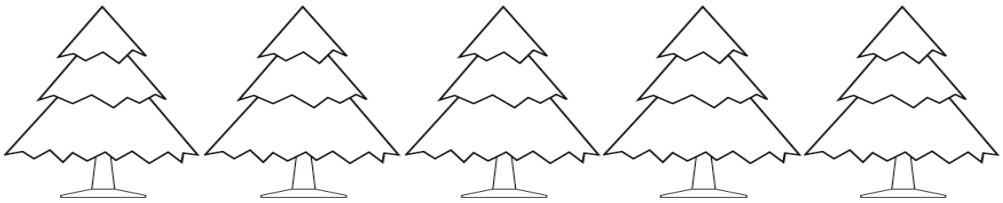

Color 5.

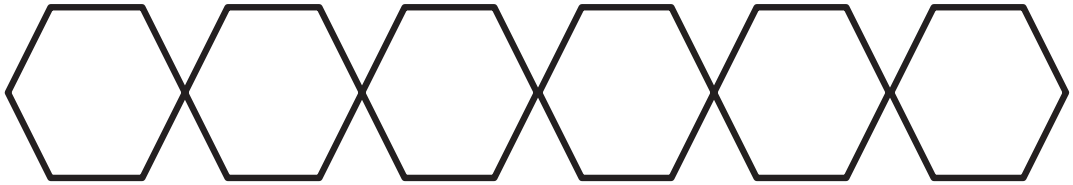

Color 6.

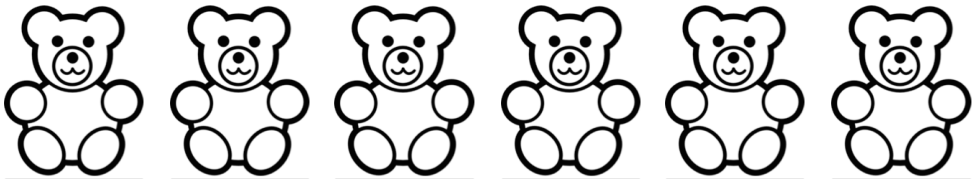

Connect the boxes with the same number.

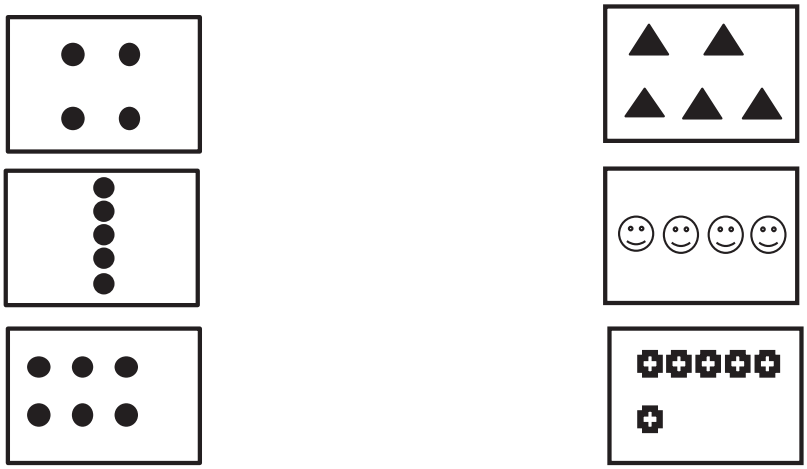

©2016 Great Minds. eureka-math.org

Name _____ Date _____

Color 5.

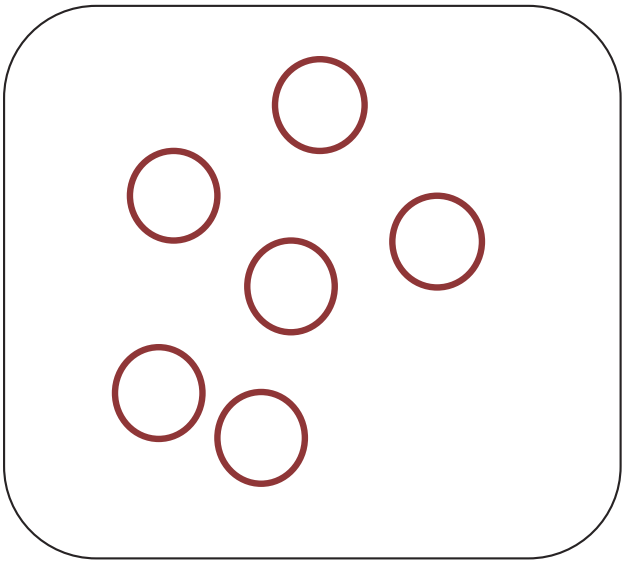

Color 6.

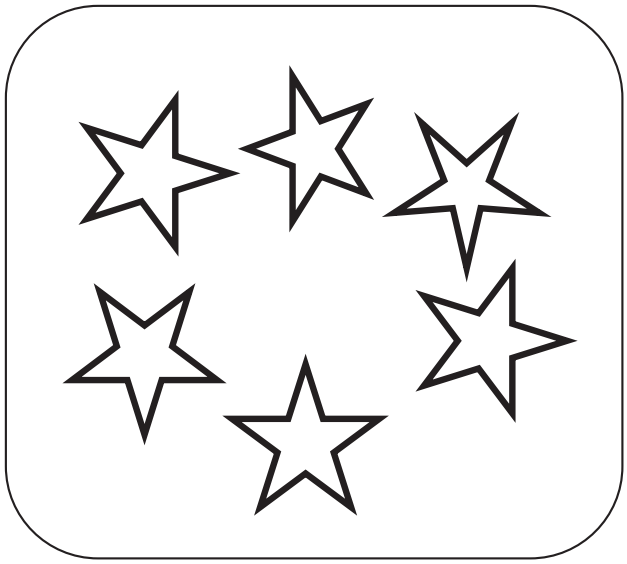

Circle 6 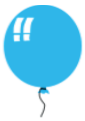 balloons.

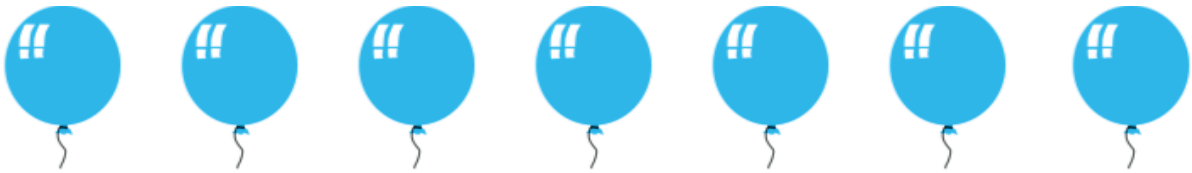

©2016 Great Minds. eureka-math.org

Name _____ Date _____

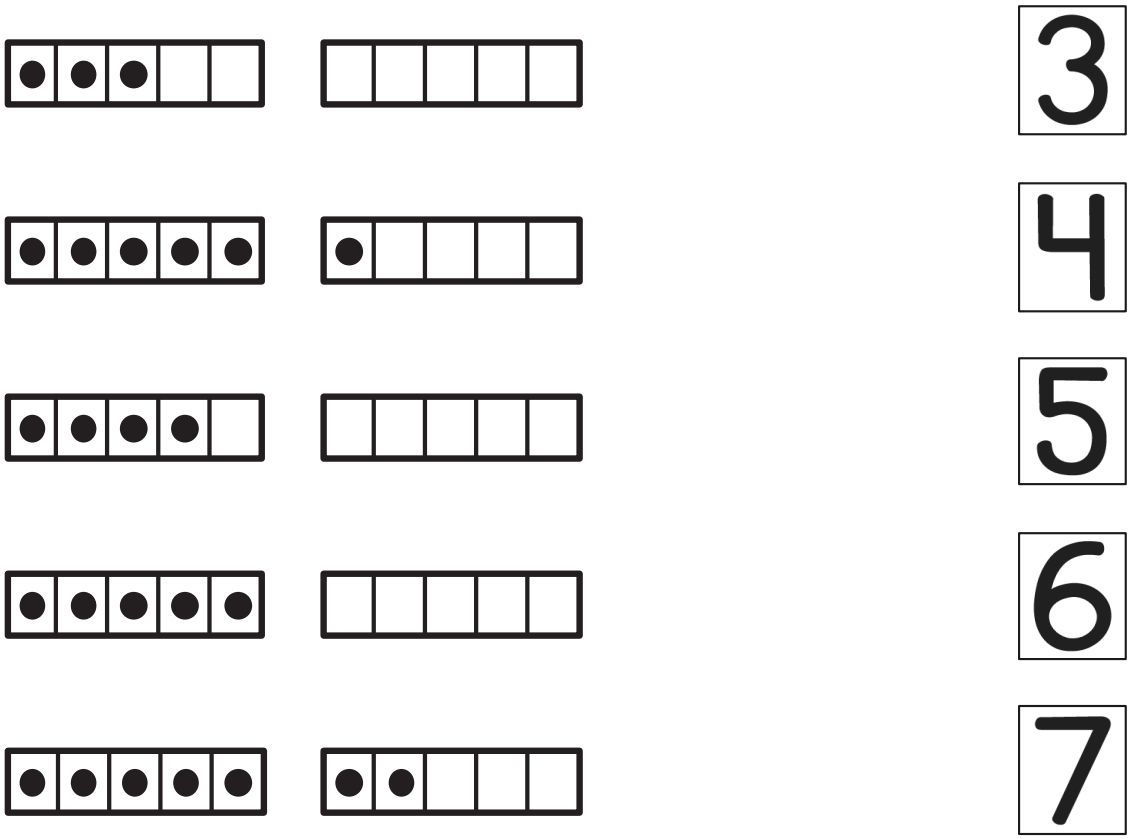

Draw a line from the 5-groups to the matching numbers.

Fill in the missing numbers.

1, ☐, 3, ☐, 5, ☐, 7

3, ☐, 5, ☐, 7

©2016 Great Minds. eureka-math.org

Name _____ Date _____

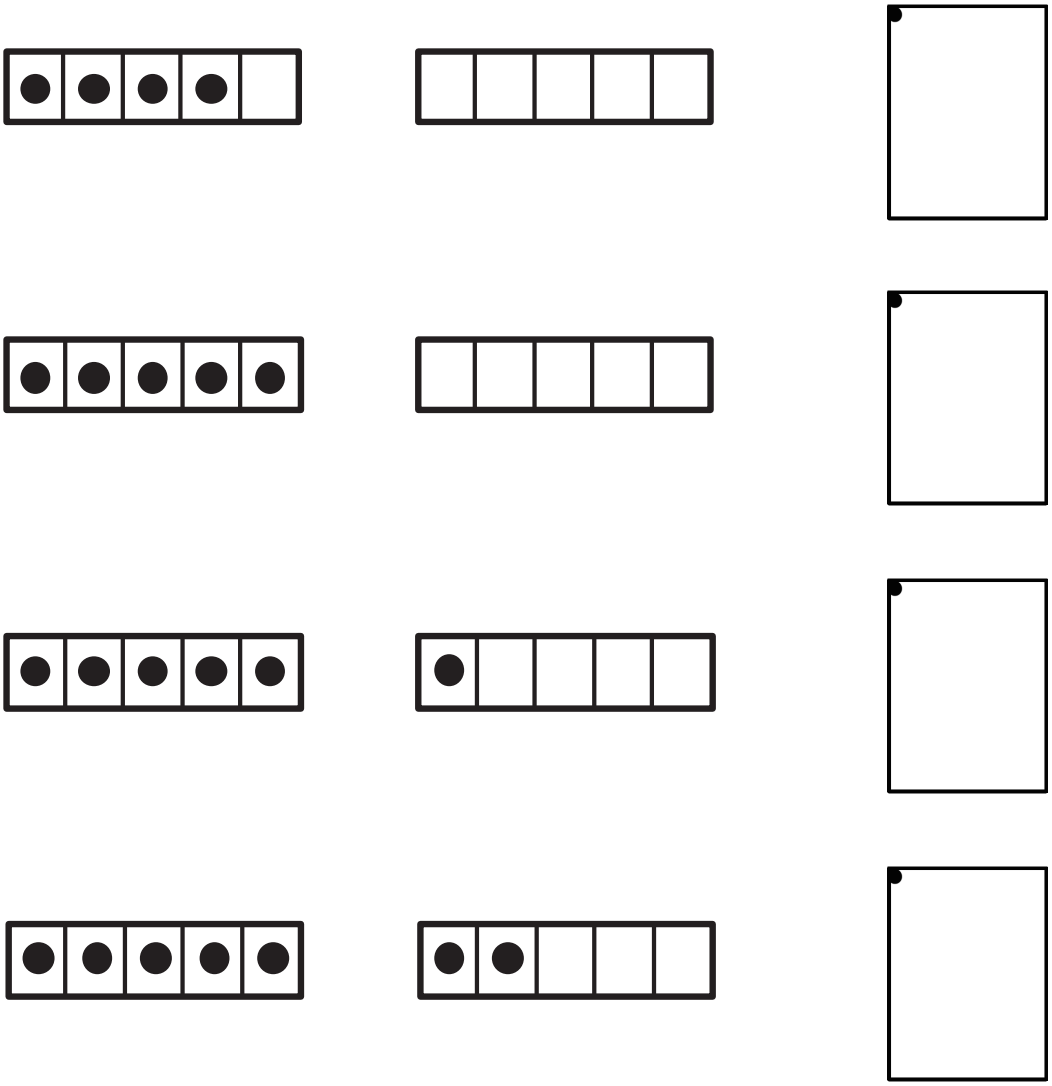

How many? Write the number in the box.

©2016 Great Minds. eureka-math.org