Name _____ Date _____

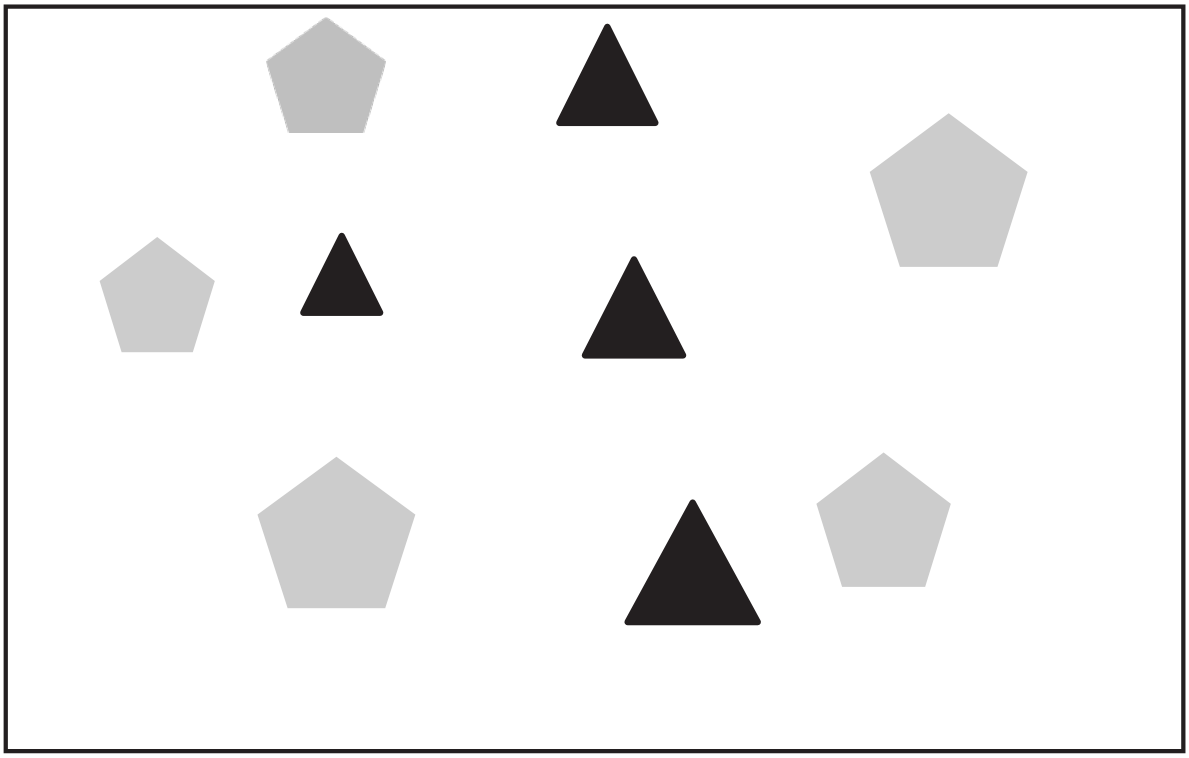

Count the shapes and write the numbers. Mark each shape as you count.

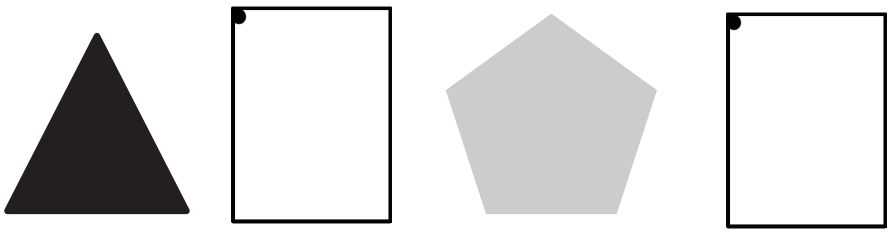

How many?

Write the missing numbers.

0, 1, 2, 3, ☐, ☐

©2016 Great Minds. eureka-math.org

Name _____ Date _____

Write the missing numbers:

1, 2, ☐, 4, ☐

5, ☐, 3, 2, ☐

☐, 3, 2, 1, ☐

☐, 1, 2, ☐, 4

©2016 Great Minds. eureka-math.org

Draw 3 red fish and 1 green fish.

How many fish are there in all? ☐

3 fish and 1 fish make ☐ fish.

Draw 2 happy faces and 3 sad faces.

How many faces are there in all? ☐

5 is the same as ☐ and ☐.

©2016 Great Minds. eureka-math.org